Math Task – Intro Fractions Name:

1.

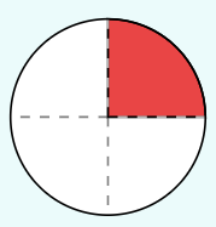

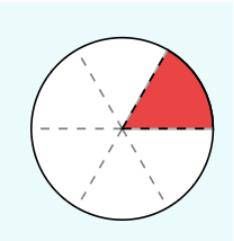

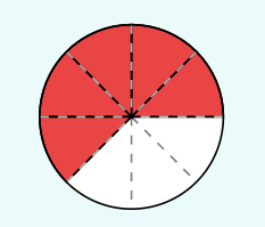

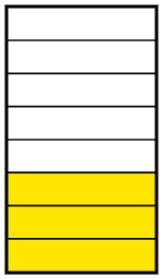

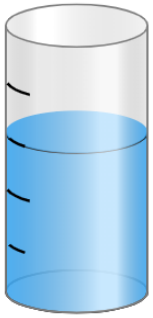

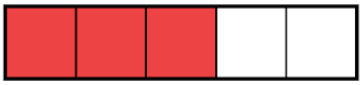

Write the fraction value beside each of the following pictures. (6 marks)

2. Draw a picture to represent the following fractions (circles, rectangles, see above for ideas). (2 marks)

$\frac{1}{2}$ $\frac{2}{3}$

3.

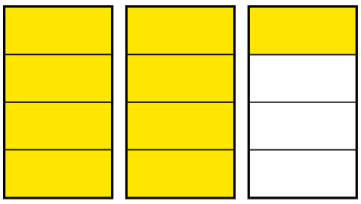

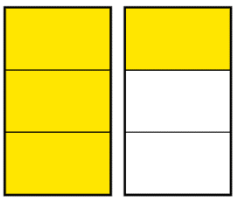

What is the value of the following mixed fractions? (4 marks)

4. Complete the chart below. (12 marks)

Fraction	Decimal	Percentage	Fraction out of 100
$\frac{3}{4}$			
$\frac{1}{8}$			
$\frac{5}{10}$			
$\frac{15}{60}$			